Mathematics

Blog worksheet

Year 3

Q1:

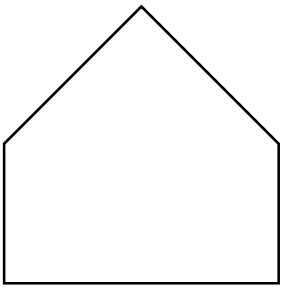

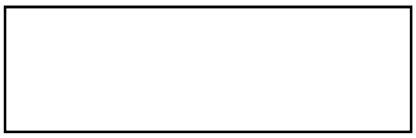

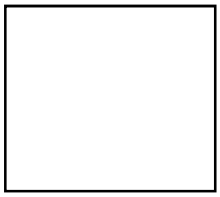

Draw all possible lines of symmetry.

_____ _____ _____

Q2:

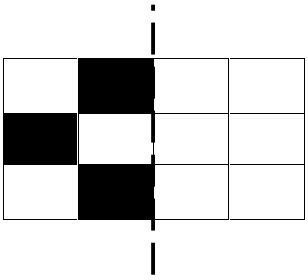

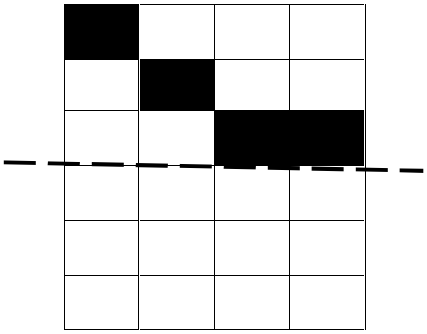

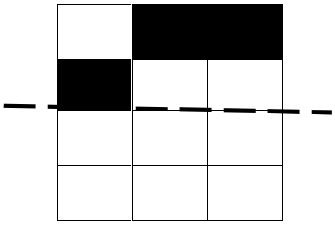

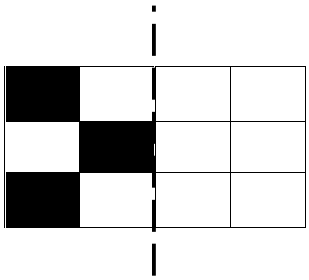

Colour the pattern in each grid to make it symmetrical.

Answer Key

Q1:

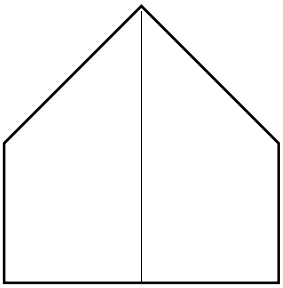

_____1_____

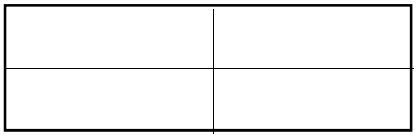

_____2_____

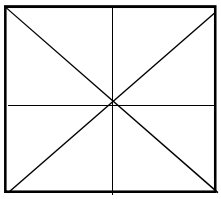

_____4_____

Q2:

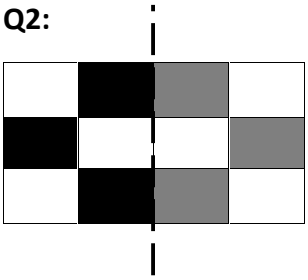

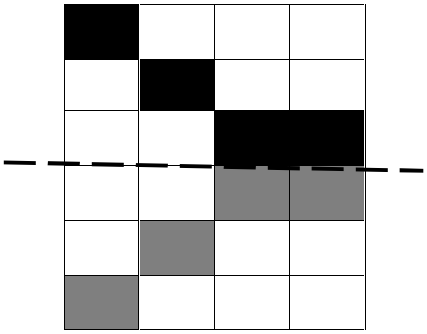

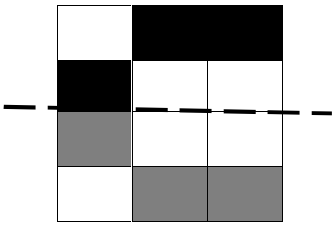

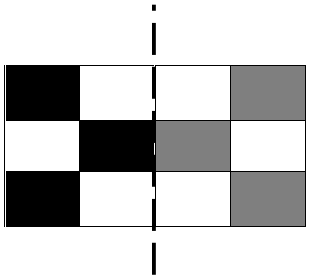